52.

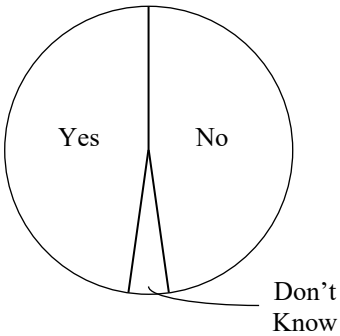

A survey about space program funding asked the question,

"Should the space program receive increased funding?"

A graph of the results is shown below.

If the survey had instead asked,

"*Given the great benefits provided by the space program*, should the space program receive increased funding?"

which of these graphs shows likely results of that question?

A.

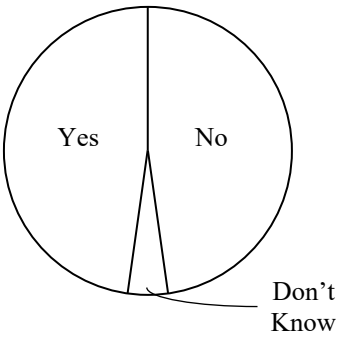

B.

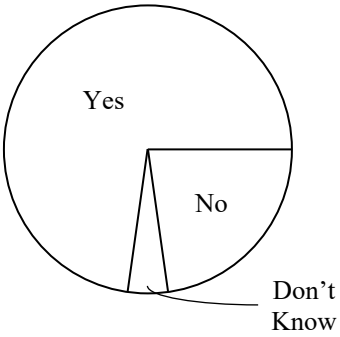

C.

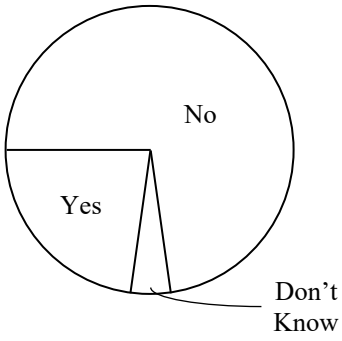

D.

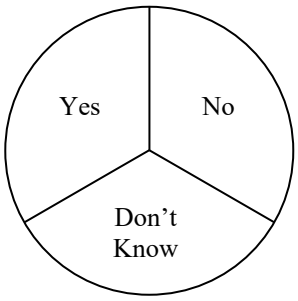

53. A group of 100 people was asked to vote on their favorite mascot for a new basketball team. The table below shows the results.

Favorite Mascot	Number of People
Lions	25
Tigers	35
Bears	15
Orcas	3
Marlins	20
Geese	2

Which graph would be an appropriate display for this information?

A.

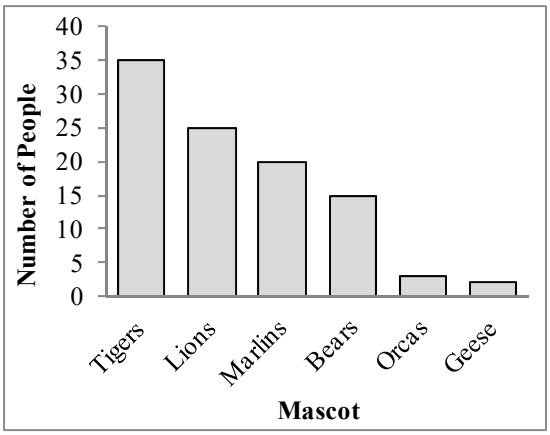

B.

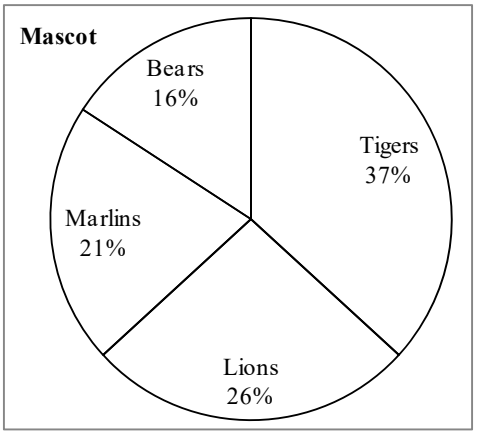

C.

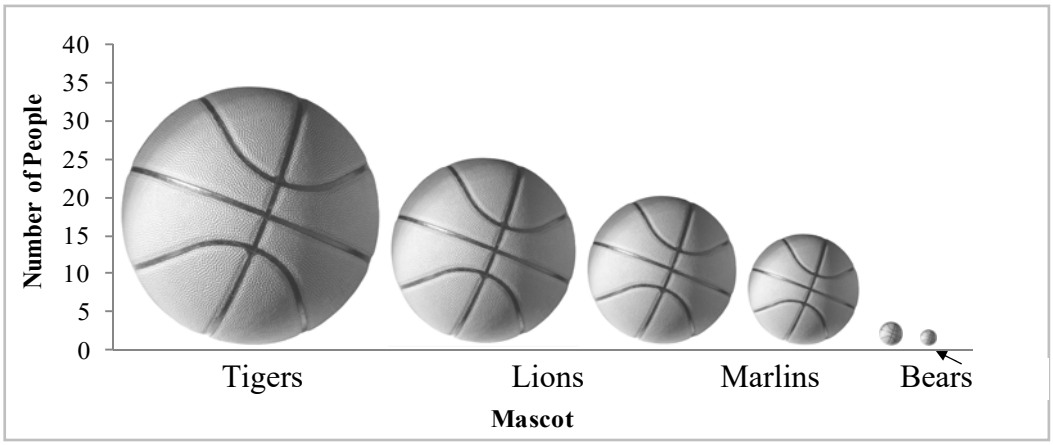
Number of People
40

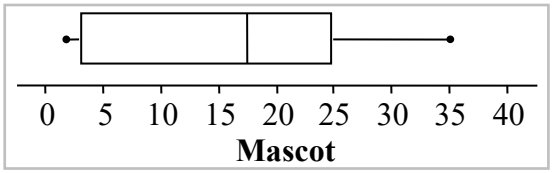

35
30
25
20
15
10
5
0
Tigers
Lions
Marlins
Bears
Mascot

D.

0 5 10 15 20 25 30 35 40
Mascot